Class - L.K.G

11-05-2020

01

Write the number that comes in between

1 ♡ 3

7 ♡ 9

4 ♡ 6

14 ♡ 16

11 ♡ 13

17 ♡ 19

21 ♡ 23

[Lord Buddha National Public School] 12-05-2020

Class - L.K.G

P.N. 2

Write the number that come just after

5 ☐ ☐

8 ☐ ☐

2 ☐ ☐

11 ☐ ☐

15 ☐ ☐

21 ☐ ☐

Lord Buddha National Public School

Class:- L.K.G

17-05-2020

93

Learn and write table of 3.

$3 \times 1 = 3$

Lord Buddha National Public School

Class-L.K.G

14-05-2020

04

Write the number that come just 'before'.

☐ 2

☐ 4

☐ 6

☐ 8

☐ 10

Lord Buddha National Public School

Class - L.K.G

15.07.2020

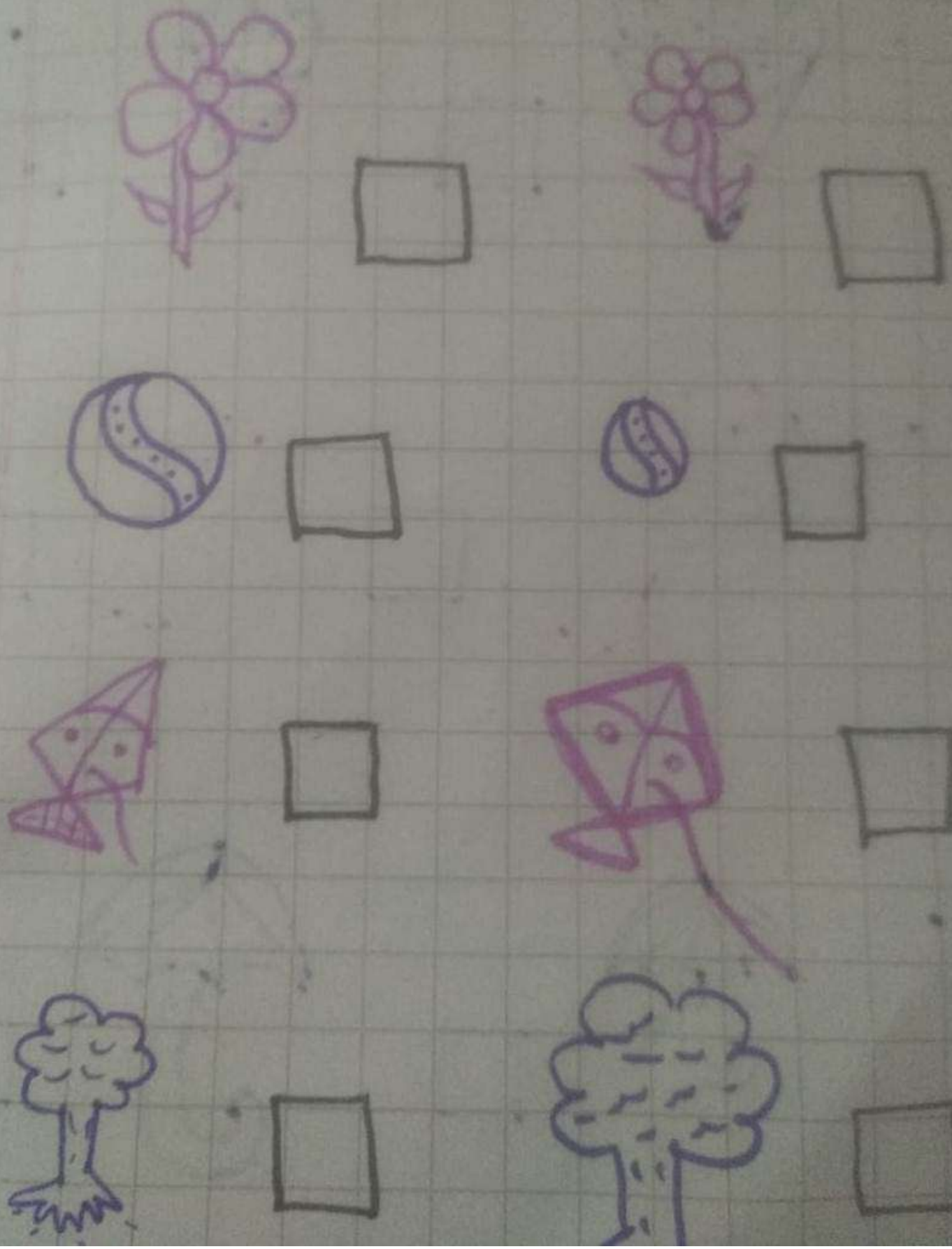

[#5]

- Tick the picture wich is short.

Lord Buddha National Public School

Class-L.K.G

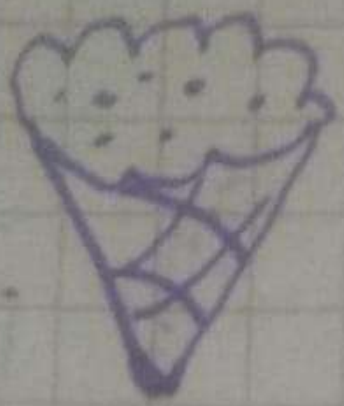

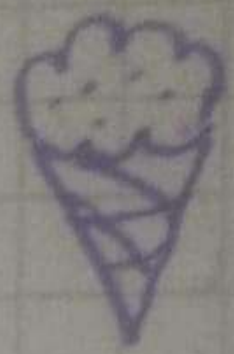

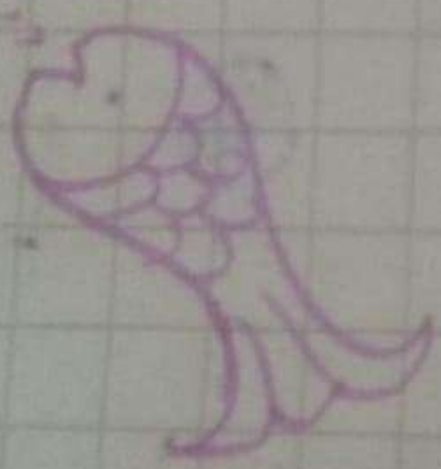

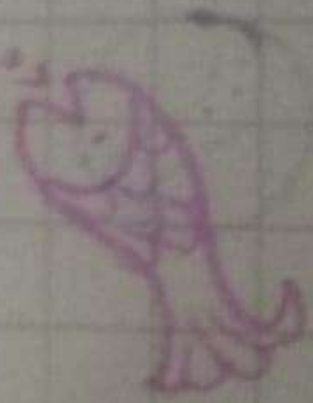

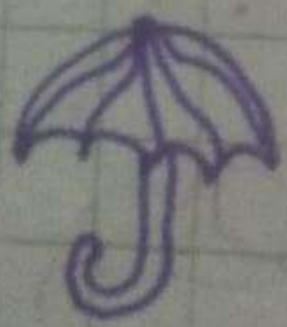

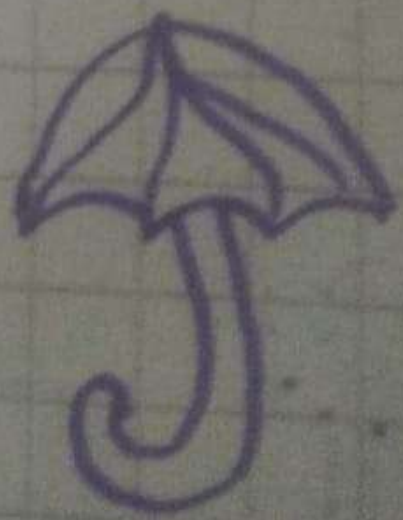

- Tick the picture which is long